Year 2: Week 3, Day 1

Odd and even numbers

Each day covers one maths topic. It should take you about 1 hour or just a little more.

1.

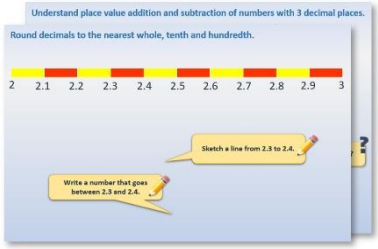

Start by reading through the **Learning Reminders**. They come from our *PowerPoint* slides.

2.

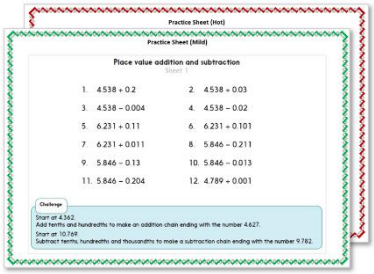

Tackle the questions on the **Practice Sheet**. There might be a choice of either Mild (easier) or Hot (harder)! Check the answers.

3.

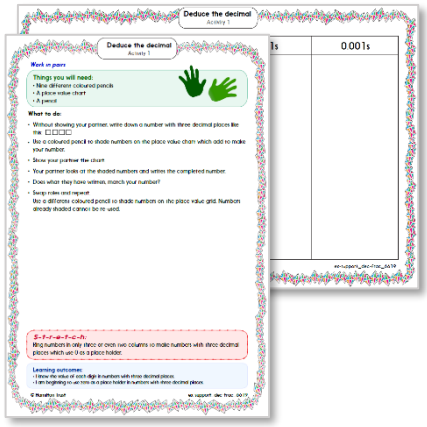

Finding it tricky? That's OK… have a go with a grown-up at **A Bit Stuck?**

4.

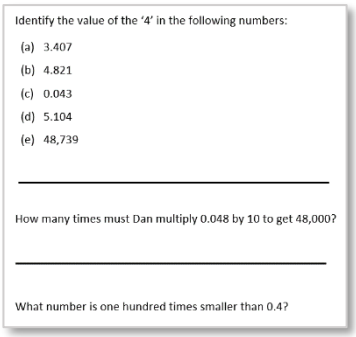

Have I mastered the topic? A few questions to **Check your understanding**. Fold the page to hide the answers!

Identify the value of the '4' in the following numbers:

(a) 3.407
(b) 4.821
(c) 0.043
(d) 5.104
(e) 48,739

How many times must Dan multiply 0.048 by 10 to get 48,000?

What number is one hundred times smaller than 0.4?

© Hamilton Trust

Learning Reminders

Recognise even numbers.

1	2	3	4	5	6	7	8	9	10
11	12	13	14	15	16	17	18	19	20
21	22	23	24	25	26	27	28	29	30
31	32	33	34	35	36	37	38	39	40
41	42	43	44	45	46	47	48	49	50
51	52	53	54	55	56	57	58	59	60
61	62	63	64	65	66	67	68	69	70
71	72	73	74	75	76	77	78	79	80
81	82	83	84	85	86	87	88	89	90
91	92	93	94	95	96	97	98	99	100

What can you say about the yellow numbers?

They are all even numbers.

Choose an even number that is less than 20.

Take this number of cubes and try to share them fairly with a friend.

Even numbers can be shared fairly.

© Hamilton Trust

Learning Reminders

Recognise odd numbers.

1	2	3	4	5	6	7	8	9	10
11	12	13	14	15	16	17	18	19	20
21	22	23	24	25	26	27	28	29	30
31	32	33	34	35	36	37	38	39	40
41	42	43	44	45	46	47	48	49	50
51	52	53	54	55	56	57	58	59	60
61	62	63	64	65	66	67	68	69	70
71	72	73	74	75	76	77	78	79	80
81	82	83	84	85	86	87	88	89	90
91	92	93	94	95	96	97	98	99	100

What can you say about the blue numbers?

They are all odd numbers.

Choose an odd number less than 20.

Take this number of cubes and try to share them fairly with a friend.

Odd numbers always leave an 'odd one' left over if you try to share them between 2 people.

© Hamilton Trust

Learning Reminders

Recognise odd and even numbers.

Look at these numbers.

136

487

835

Which numbers are odd and which are even? How can you tell?

Even numbers have 1s digits 0, 2, 4, 6, 8.
Odd numbers have 1s digits 1, 3, 5, 7, or 9.

© Hamilton Trust

Practice Sheet Mild

Odds and evens

Make 2-digit odd and even numbers from the following digits:

2 7 4 9

3 6 0 5

Challenge

Use the cards to make as many even 3-digit numbers between 400 and 500 as you can.

© Hamilton Trust

Practice Sheet Hot

Sorting numbers

Can you sort the following numbers for each sorting machine?Some numbers can go in more than one box.

60, 45, 88, 39, 90, 76, 55, 31, 50, 22, 64, 13

Multiples of 10

Multiples of 2

Even numbers

Odd numbers

Multiples of 5

Challenge

Think of three numbers that will fit into at least three of the sorting machines. Can you think of any numbers that would fit into four of the sorting machines?

© Hamilton Trust

Practice Sheet Answers

Odds and evens (mild)

Odd 2-digit numbers could include: 23, 25, 27, 29, 35, 37, 39, 43, 45, 47, 49, 53, 57, 59, 67, 69, 63, 65, 73, 75, 79

Even 2-digit numbers could include: 24, 26, 20, 34, 36, 30, 46, 40, 42, 56, 50, 52, 54, 60, 62, 64, 70, 72, 74, 76, 90, 92, 94, 96

Challenge

Use the cards to make as many even 3-digit numbers between 400 and 500 as you can.
402, 406, 420, 426, 460, 462

Sorting numbers (hot)

Multiples of 10: 60, 50 90
Multiples of 2: 60, 88, 90, 76, 50, 22, 64
Even numbers: 60, 88, 90, 76, 50, 22, 64
Odd numbers: 45, 39, 55, 31, 13
Multiples of 5: 60, 90, 45, 55, 50

Challenge

Think of three numbers that will fit into at least three of the sorting machines. e.g. Into Multiples of 10, Multiples of 2 and even numbers, any 2-digit number ending in a zero, e.g. 50, 70, 80, etc.

Can you think of any numbers that would fit into four of the sorting machines? e.g. Into Multiples of 10, Multiples of 2, Multiples of 5 and even numbers, 10, 20, 30, etc.

© Hamilton Trust

A Bit Stuck?
Blues and twos

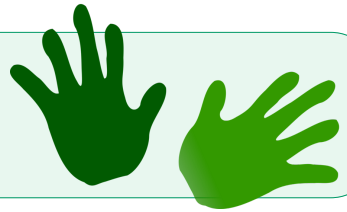

Things you will need:
- A set of blue cards (2, 4, 6... 20)
- A set of yellow cards (1, 3, 5... 19)

Work in pairs

What to do:

- Take the blue cards and put them in order.
- Count in 2s along the line of cards.
- Close your eyes whilst your partner turns over a card in the line.
- Open your eyes. Which number do you think your partner turned over? Count in 2s along the line to check.
- Now turn over the card. Were you right? If so, collect a cube.
- Now swap roles, so you turn over a card for your partner.
- Keep taking turns.
- Who collected most cubes?

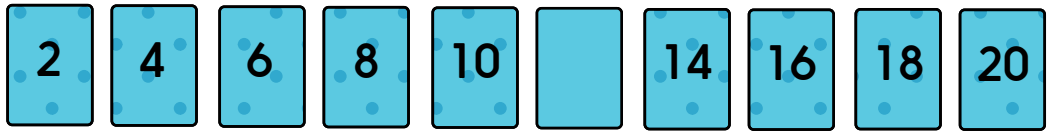

- Now play with the yellow cards.

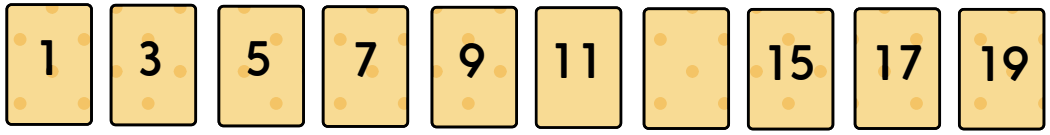

S-t-r-e-t-c-h:
Shuffle the blue cards. Take one. Count in 2s to that number. Your partner carries on the count to 20. Swap roles and use the yellow cards

Learning outcomes:
- I can count in 2s from 1 and 2.
- I am beginning to count in 2s from other numbers.

© Hamilton Trust

A Bit Stuck?

Blues and twos

2	4	6	8	10
12	14	16	18	20

© Hamilton Trust

A Bit Stuck?
Blues and twos

1	3	5	7	9
11	13	15	17	19

© Hamilton Trust

Check your understanding:
Questions

How many numbers between 0 and 30 (including 30) are even?
Are there the same number of odd numbers?

True or False: Odd numbers are always made of 'a multiple of 2 and 1 more'?

Write even or odd beside each number:

a) 368

b) 492

c) 661

How did you know the answer?

Fold here to hide answers

Check your understanding
Answers

How many numbers between 0 and 30 (including 30) are even?
15 numbers - 2, 4, ….. 30.
Are there the same number of odd numbers?
Also 15 - 1, 3, 5 …. 29.

True or False: Odd numbers are always made of 'a multiple of 2 and 1 more'? This is true since multiples of 2 are even and an odd number always follows an even one.

Write even or odd beside each number:

a) 368 even

b) 492 even

c) 661 odd

How did you know the answer? By checking the 1s digit.

© Hamilton Trust